HOLIDAY HOMEWORK
ENGLISH
CLASS IV

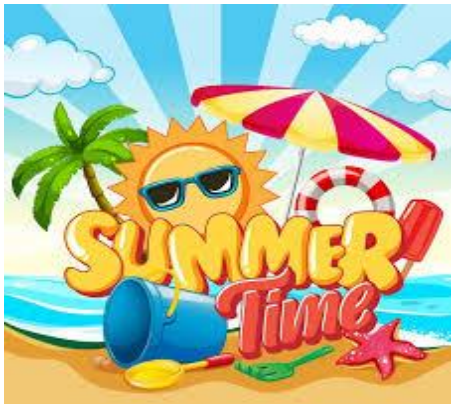

Hurray!! The summer holidays are here…. It's time to take break, sit back and enjoy a few weeks on holiday. To keep the little ones engaged and be in touch with the learnings done in class, activities are designed with a motto of 'fun and frolic'. It is easy to bloom, then to be a bud, but you are responsible young members of the nation and its your duty to follow rules. Here are some holiday activities designed for creative utilization of time. Give a flight to your imagination and spend time purposely.

Some points to be remember

- Drink plenty of juice and water to avoid dehydration.
- Make hand washing and hygiene a part of your routine.
- Holiday Homework will be assessed on the basis of creativity and efforts of the students.
- It's the perfect time to enhance your speaking skills and vocabulary by conversing in English with your family and siblings.
- Holiday homework should be your authentic creative work.
- Encourage your children to read books to enhance their language skills. Reading will also boost their interpretative skills and provide them valuable literary experience.
- **All the students are required to revise the syllabus of all subjects covered so far thoroughly.**

- **DATE OF SUBMISSION OF HOLIDAY HOMEWORK:**

DATE	DAY	SUBJECT
7/7/25	MONDAY	ENGLISH
8/7/25	TUESDAY	HINDI
9/7/25	WEDNESDAY	MATHEMATICS
10/7/25	THURSDAY	EVS

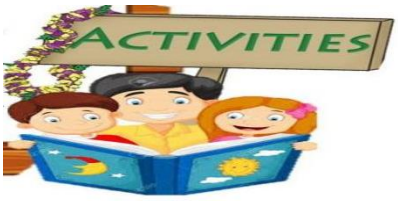

- **Paper Bag puppets:** Make paper bag puppets to tell an amazing puppet story using these puppets.
- **Cooking time**: Cook a simple dish with your grandparents and write its recipe. (do it on A4 Sheet)
- Make a **comic book** of your own taking clues from the story **TENALI RAMAN /AKBAR & BIRBAL.** Draw pictures and write the dialogues in the bubbles.

READING TIME:

Reading is important because it develops the mind. Understanding the written word is one way the mind grows in its ability. Reading helps to develop language skills. It also helps to learn & listen.

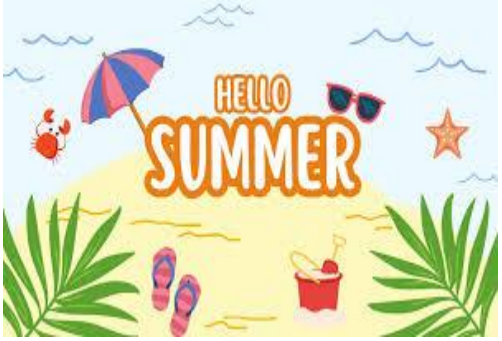

Read the following books.

***Black Beauty** by Anna Swell

***Gulliver's Travels** by Jonathan Swift

***Arabian Nights Stories**

CREATIVE WRITING : Do one-page cursive writing neatly for fifteen days regularly on a separate notebook.

Learn all the syllabus of Periodic Test -1

- **Make colourful chart on the following topics according to your Roll No's:**

Roll No.	Topic
1 To 10	Any creative Poem
11 To 20	Nouns-Its kinds
21 To 30	Tenses
31 onwards	Adjectives

WORKSHEET

NAME _____ SEC _____ ROLL NO _____

Q1.

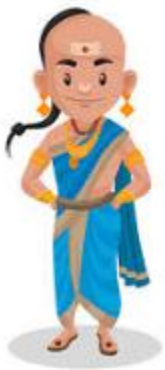

Read the following story carefully and answer the questions given at the end.

Once upon a time there a lived a boy named Ram in a Tenali Village. As the family responsibilities of Ram grew, he started looking for some better livelihood opportunities. Coincidentally, Rajguru of Vijaynagar royal court was visiting Tenali village. Ram tried his level best to please the Rajguru. In turn the Rajguru promised that he will convince King Krishnadev to appoint Ram as an advisor in his royal court. However, the Rajguru was cunning person and he simply dismissed the Ram's matter after returning to Vijanagar. After waiting for long, Ram went to Vijaynagar city on his own and planned to visit an esteemed poet of royal court – Thimanna. Thimmana was impressed with Ram's intellect and he gifted Ram a pearl pendent received by him from King Krishnadev Raye. Next day Ram entered the Royal court. King Krishnadev Raaye was amazed to see the royal pendent around a stranger's neck. When inquired about it, Tenali replied that he is the one who has won the heart of the person dearest to you – Thimanna. Even King was impressed with Rama's intelligence and humor, so he appointed Rama as his royal advisor and awarded him a new name – Tenali Rama.

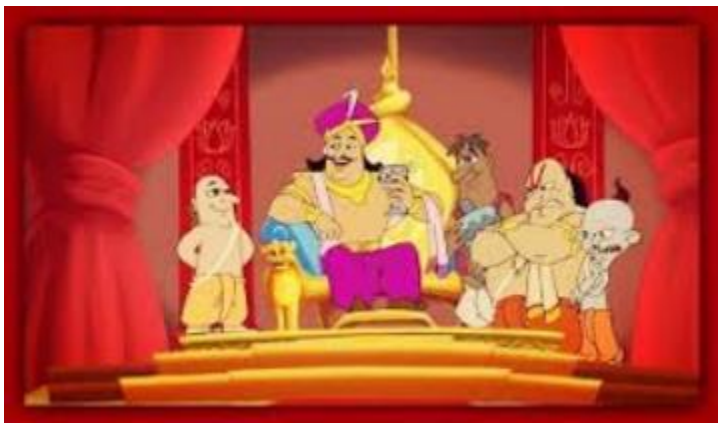

Choose the correct option:

1. The name of the Ram village was.

a. Tenali village b. Vijaynagar c. Thimanna

2. Who convince King Krishnadev to appoint Ram as an advisor in his royal court?

a. Rajguru b. Villagers c. friends

3. Who was impressed first with Ram's intellect?

a. king b. Rajguru c. Thimanna

4. What did Thimanna gifted Ram?

_____

_____

_____

5. Why did Ram go to Vijaynagar?

_____

_____

_____

6. Find the synonyms of the following words from the passage.

a) Surprise _____

b) Reward _____

7. Give the suitable title or heading to the story.

_____

Q2. Choose the correct words from those given in brackets.

a. In Goa, I could _____ the _____from my hotel. (sea, see)

b. At the zoo, I saw a _____as dark as my _____. (hare, hair)

c. The wind _____the _____kite up towards the sky. (blue, blew)

d. 'The _____is shining,' said Pihu to her _____. (Sun, son)

e. Robin has become so _____from the last on _____. (week, weak)

Q3. Underline the common noun and circle the proper noun.

a) Oscar told his uncle about an accident.

b) The tourist visited Agra and saw the Taj Mahal.

c) Tigers are found in different countries.

d) Dr. Rao is a famous doctor.

e) Sri Lanka is an Island.

f) Riyadh is a big city.

Q4. Fill in the blanks with suitable articles.

a) I wanted to be _____ scientist in _____ future.

b) _____ sun rises in _____ East.

c) This is _____ real diamond ring. It's _____ expensive one.

d) I saw _____ dolphin show yesterday and had _____ice-cream after _____ show.

e) _____ Everest is _____ highest peak in _____ world.

f) She met with _____ accident last Wednesday.

Q5. Use punctuation marks wherever necessary for the following sentence given below.

a) we travelled to jaipur by bus

_____

b) i had stuffed paratha curd and salad in lunch

_____

c) look the thief is running

_____

d) mr kapoor's family is warm friendly and nice

_____

e) gosh it smells so bad

_____

अभ्यास कार्य पत्रिका 2025- 26

कक्षा - चतुर्थ

विषय - हिंदी

नोट-

- कार्य करते समय स्वच्छता का विशेष ध्यान रखें।
- समस्त लिखित कार्य अपनी कक्षा कार्य कॉपी में करें।

अभ्यास कार्य पत्रिका

प्रश्न 1 नीचे दिए गए अपठित गद्यांश को पढ़कर पूछे गए प्रश्नों के उत्तर दीजिए।

रविवार को साप्ताहिक छुट्टी रहती है। उस दिन बच्चे, बूढ़े, जवान, स्त्रियाँ आदि सभी आराम करते हैं। ऐसे ही एक रविवार को सूरज ने सोचा, 'क्यों न आज मैं भी छुट्टी मनाऊँ। आखिर मुझे भी तो आराम करने की आवश्यकता है।' यह सोचकर सूरज आकाश से एकाएक गायब हो गया। धरती पर चारों तरफ अँधेरा हो गया। पूरे एक दिन आराम करने के बाद भी सूरज काम पर नहीं लौटा। वह आराम करने का आदी हो गया। धरती पर चारों तरफ़ हा-हाकार मच गया। एक पौधा परेशान होकर बोला, "सूरज की किरणें ही हमें जिंदा रखती हैं। मैं तो उसके बिना नहीं रह सकता।" यह कहकर वह भी पृथ्वी से गायब हो गया। उसके फूल-पत्ते कुम्हलाकर नीचे गिर गए। इसी तरह से सारे पेड़-पौधे धरती से गायब हो गए। लोग भूखों मरने लगे।

1. छुट्टी के दिन आप क्या-क्या करते हैं?

---

2. सूरज आसमान से गायब क्यों हो गया?

---

3. पौधों को सूरज की आवश्यकता क्यों पड़ती है?

---

4. गद्यांश में से ढूँढ़कर विलोम शब्द लिखिए।

पाताल ..... उजाला .....

रात ..... अनेक .....

5.

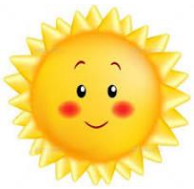

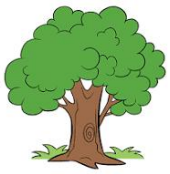

नीचे दिए गए चित्रों के समानार्थी शब्द लिखिए।

6. गद्यांश का उचित शीर्षक लिखिए।

प्रश्न 2 नीचे कुछ भाषाओं के नाम दिए गए हैं उनकी लिपियों के नाम लिखिए।

हिंदी ..... अंग्रेज़ी .....

मराठी ..... संस्कृत .....

पंजाबी ..... उर्दू .....

प्रश्न 3 वाक्य पढ़कर सही (✓) और गलत (X) का चिह्न लगाइए।

- उर्दू भाषा फ़ारसी लिपि में लिखी जाती है। ( )
- हिंदी की लिपि रोमन है। ( )
- भाषा के पाँच रूप होते हैं। ( )
- अंग्रेज़ी अंतर्राष्ट्रीय भाषा है। ( )
- वाद-विवाद मौखिक भाषा का रूप है। ( )

प्रश्न 4 वर्ग पहेली से भारतीय और विदेशी भाषाएं छांटकर उचित कॉलम मे लिखिए।

ते	लु	गु	जा	पा	नी
ची	नी	ज	बं	फ्रें	च
ता	दि	रा	गा	उ	अं
मि	चू	ती	ली	औ	गू
फ्रां	सी	सी	अं	ग्रे	ज़ी
दि	म	ल	या	ल	म

भारतीय भाषाएं **विदेशी भाषाएं**

....

....

....

....

प्रश्न 5

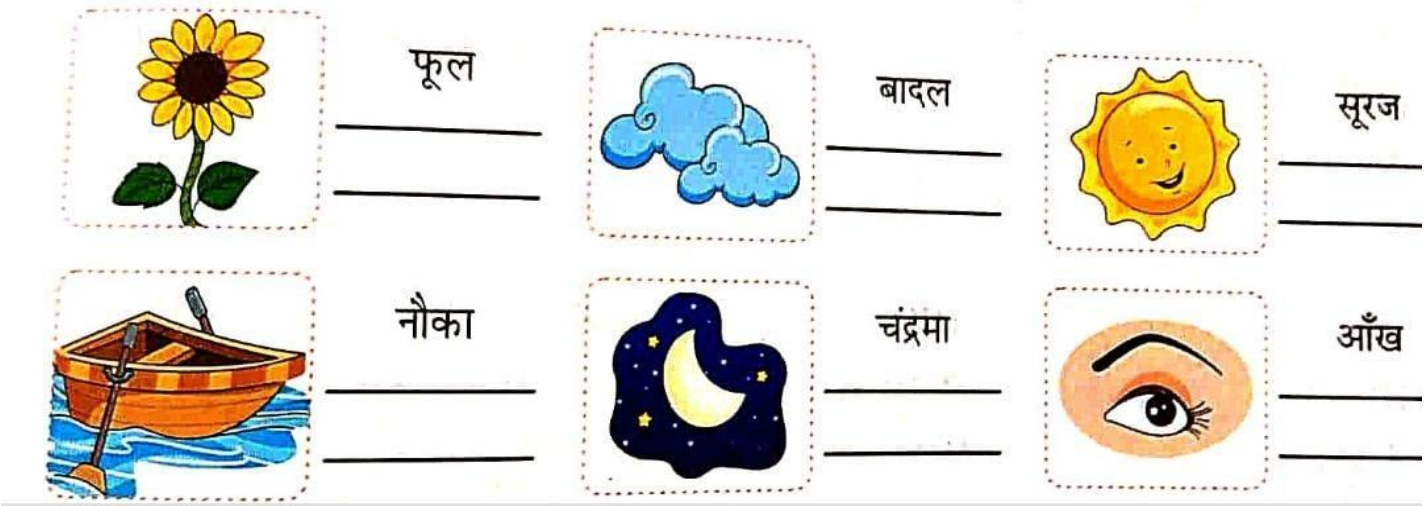

चित्र देखिए और उनके दो दो नाम लिखिए -

प्रश्न 6

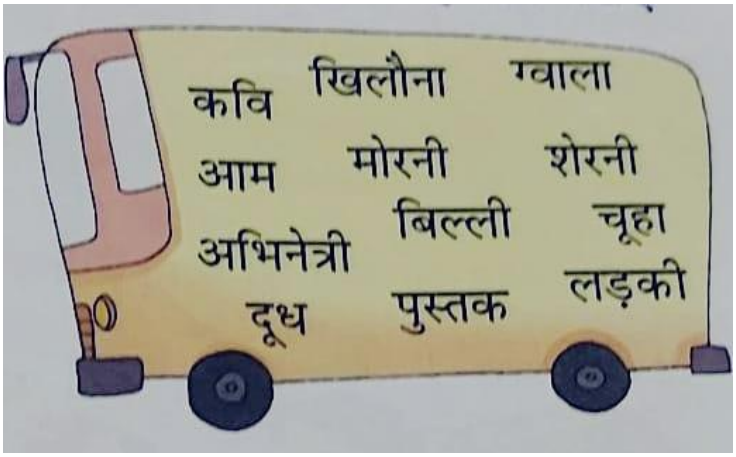

दिए गए स्त्रीलिंग और पुल्लिंग शब्दों को अलग-अलग करके उनके स्थान पर लिखिए -

पुल्लिंग - ....

....

....

स्त्रीलिंग ....

....

....

लिखित कार्य

प्रश्न 7 ग्रीष्मावकाश में आप अपने परिवार के साथ कहां घूमने गए इस विषय पर एक अनुच्छेद लिखिए।

प्रश्न 8

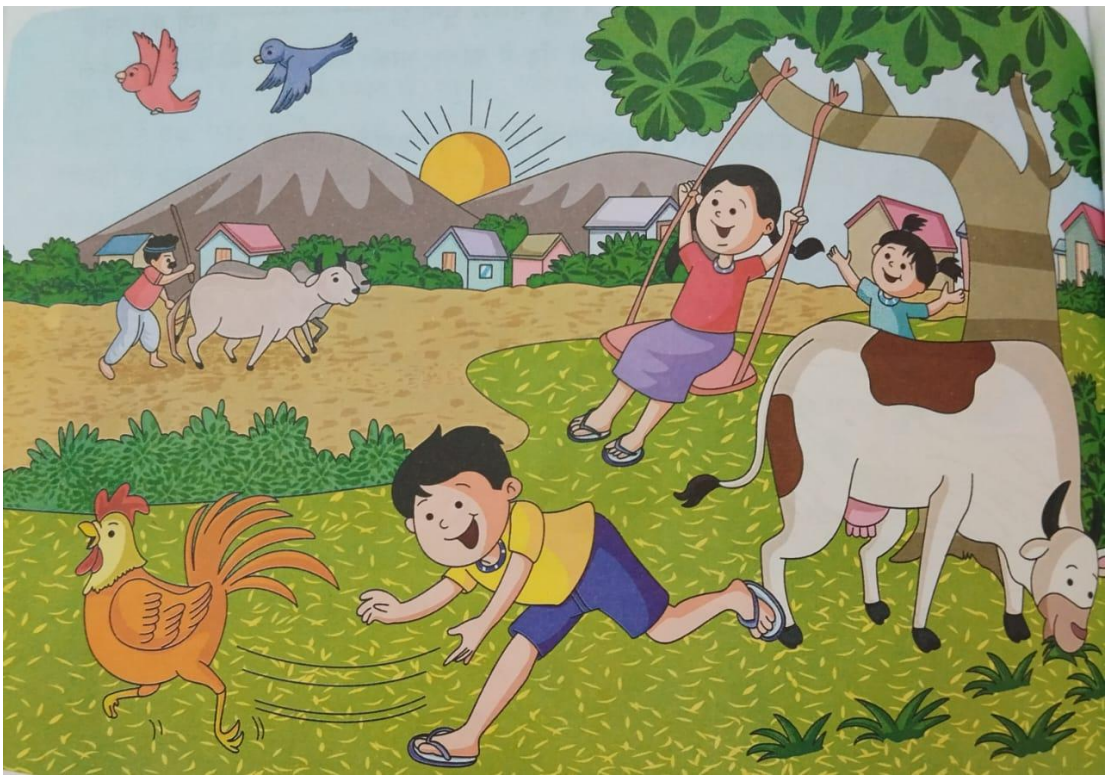

नीचे दिए गए चित्र को देखिए और उसका वर्णन कीजिए।

- **इकाई परीक्षा हेतु पाठ 1 एक किरण तथा पाठ 2 जैसा सवाल वैसा, जवाब के प्रश्न उत्तर याद कीजिए।**

रचनात्मक कार्य

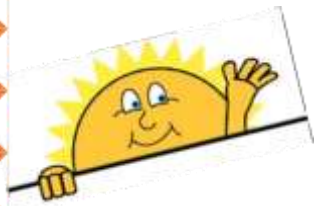

- **अपने क्रमांक अनुसार दिए गए विषय पर आकर्षक सुन्दर चार्ट बनाइए।**

अनुक्रमांक	विषय
1-20	वन है तभी जीवन है
21-31	पाठयपुस्तक के अतरिक्त कविता
31से आगे	प्रदूषण मुक्त संसार

HOLIDAY HOME WORK
MATHEMATICS

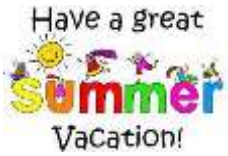

- LEARNING – Learn tables from 2 to 20.
- PRACTICE WORK – Do practice of the following

  Ch – 1 Place Value and Ch-2 Addition and Subtraction for Periodic Test-1.
- All the students are required to revise the syllabus covered so far thoroughly.
- Practice the questions given in book and workbook.

ACTIVITY CORNER

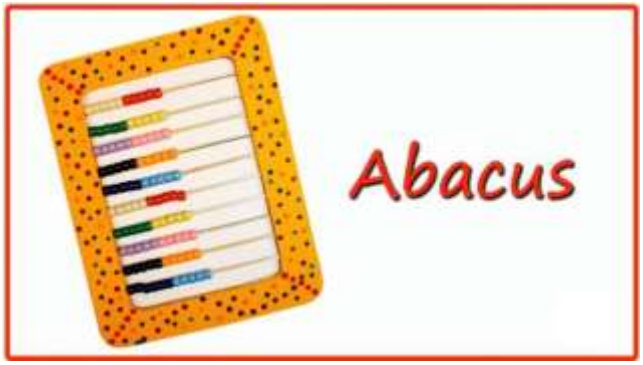

An Abacus is a great way for visual and tactile learners to learn about numbers and arithmetic.

- Make a beautiful and creative model of Abacus.

[Reference video link: https://www.youtube.com/watch?v=4XITnI8mTE8]

- Make a creative chart on Roman Numerals with Hindu-Arabic Numbers showing numbers 1 to 30.

WORKSHEET – 1

NAME: _____ CLASS : IV SECTION: _____

Solve the following word problems.

1.

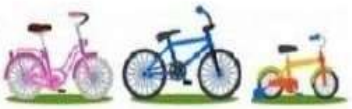

A bicycle company sold 75,890 bicycles in May and 63,458 bicycles in June. Find the total number of bicycles. [bicycles.]

2.

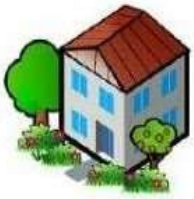

A man sold his two houses for Rs.4,58,000 and Rs.3,75,000 respectively. Find the total amount of money he got. [rupees.]

3.

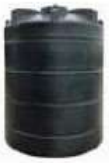

One water tank has the capacity of 42,812 litres and the other water tank has the capacity of 2,14,560 litres. Find the total capacity of the two tanks. [litres.]

4.

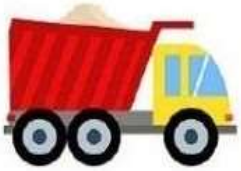

The weight of one truck is 15,450 kg and the weight of another truck is 38,658 kg. Find the weight of the two trucks. [kg.]

5.

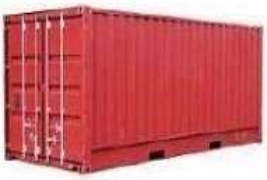

The weights of two containers are 4,56,789kg and 3,05,314kg respectively. Find their total weight. [kg.]

6.

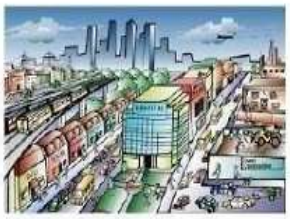

The population of a town is 6,28,347. If 4,87,264 are females, find the number of males. [males.]

WORKSHEET - 2

NAME: _____ CLASS : IV SECTION: _____

I. Write the number names.

a. 3,89,009 =

_____

b. 4,00,034 =

_____

c. 89,129 =

_____

d. 52,060=

_____

e. 4,02,098 =

_____

II. Write in figures.

a. Two lakh seven hundred = _____

b. Seven lakh, five thousand four hundred six = _____

c. Forty two thousand one hundred ninety four = _____

d. Twenty five thousand fifty three = _____

e. Five lakh three = _____

III. Write the place, place value and periods for the underlined digit.

Number	Place	Place value	Periods
6,70,096			
7,**5**8,007			
9,15,**0**57			

WORKSHEET - 3

NAME: _____ CLASS : IV SECTION: _____

MaTH PUZZLES BOX

		7	18
	4	3	15
2			13
15	12	19	

	7		19
4			12
	8	3	16
18	17	12	

1			10
	7		20
6	3		16
14	15	17	

2		9	15
		4	17
1			10
8	15	19	

7			18
	2	6	11
5			15
15	15	14	

	5		15
3			14
	3	9	16
15	14	16	

WORKSHEET - 4

NAME: _____ CLASS : IV SECTION: _____

Place Value and Face Value

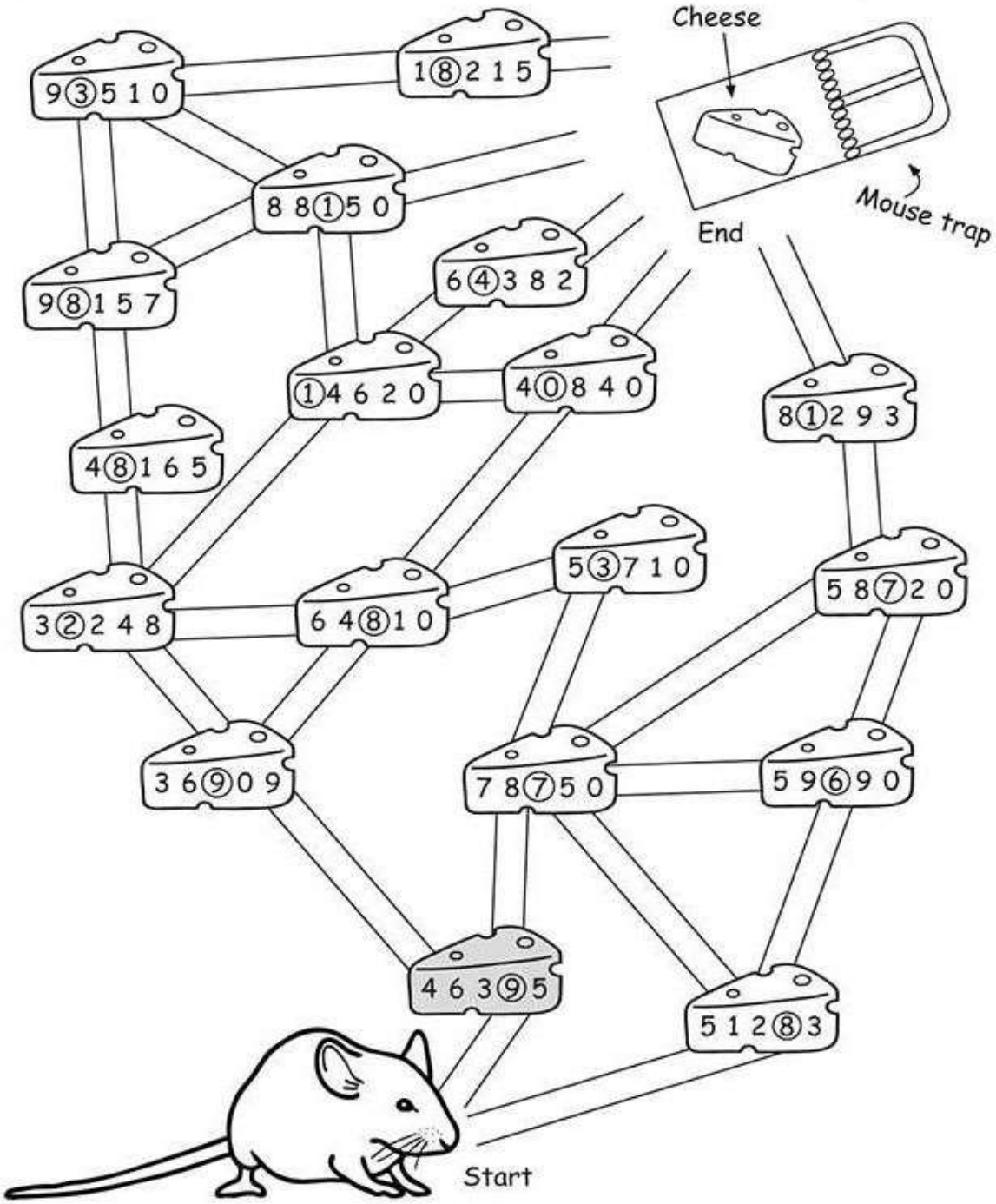

Compare the place values of encircled digits. The mouse eats the cheese with bigger place value each time. Colour the cheese pieces which will lead the mouse to reach the mouse trap.

WORKSHEET - 5

NAME: _____ CLASS : IV SECTION: _____

Solve the following subtraction equations and write your answer in the space provided

95,173 - 25,809 =	34,717 - 8,167 =	59,035 - 6,828 =	95,684 - 41,701 =
60,387 - 1,009 =	83,872 - 36,501 =	48,187 - 21,214 =	34,073 - 4,275 =
97,345 - 92,956 =	57,585 - 46,560 =	7,655 - 140 =	11,093 - 5,651 =
56,415 - 14,338 =	76,735 - 17,445 =	71,406 - 3,590 =	6,112 - 551 =
17,009 - 8,113 =	9,345 - 772 =	81,009 - 8,113 =	62,819 - 698 =

SUMMER ASSIGNMENT (2025-26)

CLASS- IV

E.V.S

- **SCRAP BOOK**

  Choose any two states of India. For each state, collect information and pictures on the following topics: -

  a) Where the state is located on the map of India (Include a map).

  b) The capital of state and the language spoken.

  c) Which festivals are celebrated (Include pictures).

  d) Cuisine (Include pictures)

  e) Important monuments, historical places, or tourist places (Include pictures).

  Arrange the information and pictures neatly in a scrapbook. Write captions for each picture and heading for each topic, make the scrapbook colourful and attractive.

(NOTE: Do the following in your EVS notebook)

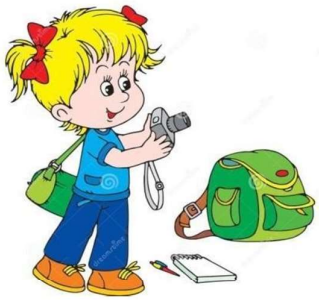

- Map Work

  Obtain a political map of India. On the map, do the following

- Colour and label all the states and their capitals.

- Yoga and its importance

  Exercise is important to stay healthy. Yoga, an ancient method of exercise practised in India, also helps in keeping our body fit. Let us check how much you know about yoga asanas.

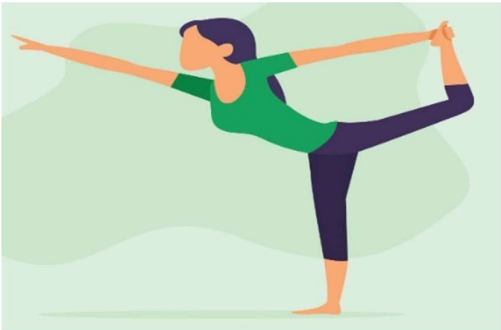

(a)

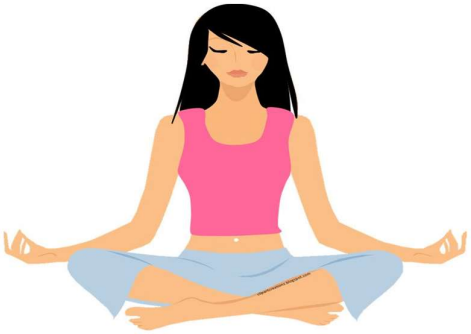

(b)

Identify these poses (asanas) and write about their benefits (in short).

- WORLD ENVIRONMENT DAY (June 5th)

a) **Plant a sapling**: - Take a picture of yourself planting the sapling and write few lines about why you planted it and how you will take care of it in EVS Notebook.

b) **Give a new life to old Materials**: - Collect recyclable materials like cardboard boxes, plastic boxes, plastic bottles, newspapers, or bottle caps. Use your creativity to make a piece of art or a useful item (for e.g. Paper bag from newspaper).

c) Make a chart paper on "**Prevention and control of Dengue**."

d) Make a poster on "**Flood Management, highlighting causes, effects, and preventive measures**" (Poster size- A3)

- Enhance your vocabulary
  Read Chapter- 11 Mouth, Teeth & Tongue from your textbook and prepare a list of fifteen words.

  - **LEARN & PREPARE FOR PERIODIC TEST -1**

    Chapter 1- My Family
    Chapter 3- Our Sense organs
    Chapter 10- The Journey of food

- **Make a chart according to your Roll No.**

Roll No.	Topics
1 to 10	Sources of Water
11 to 20	Structure of Flower
21 to 30	Diversity in India
31 to 40	Our helping hands
41 onwards	Clean India, Green India

HAVE A WONDERFUL & ENVIRONMENTALLY CONSCIOUS SUMMER HOLIDAY!

PRACTICE WORKSHEET (2025-26)
CLASS – IV
EVS

Name :_____Sec :_____Roll No:_____

Q1.

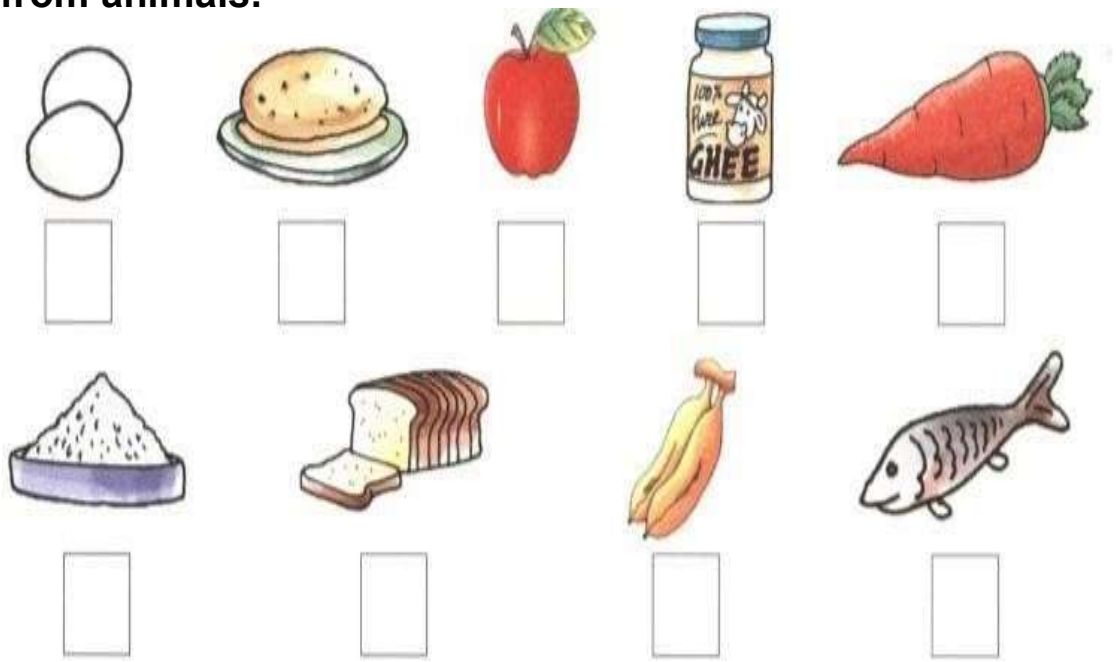

Identify the sources of food from plants or animals. Write P for sources that we get from plants and A for sources that we get from animals.

Q2.

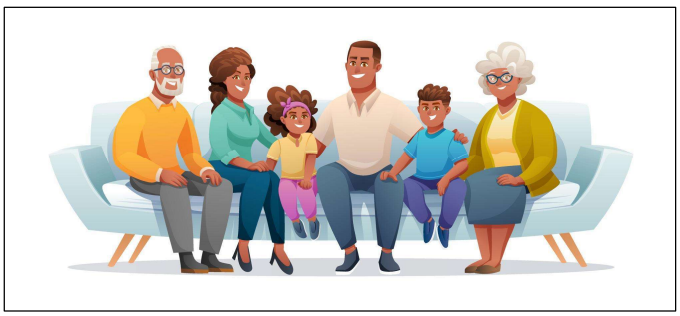

Identify the picture and write it's significance.

Q.1

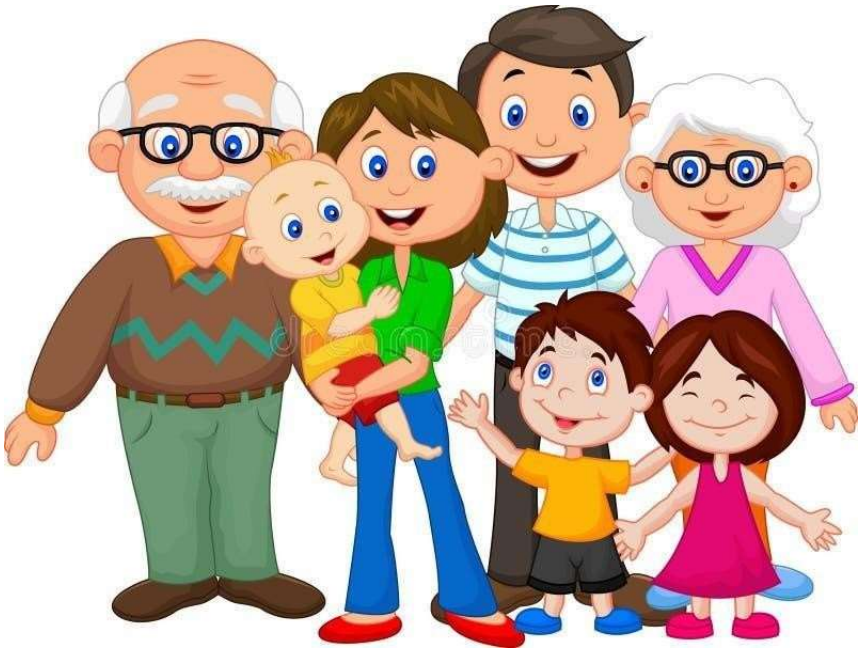

Fill in the blanks using words from the box.

EXTENDED	JOINT
SINGLE PARENT	
PATERNAL	VALUES

1. Brother of your father is your _____ relative.
2. Rohan lives with his mother only. His family is a _____ family.
3. Priya, Krisha, Aman, Rohit all are cousins. They live together with their parents and grandparents. They are a part of_____ family.
4. Akhil lives in Delhi and Deepti lives in Punjab. Both are cousins. They are related to each other as a part of _____ family.
5. Grandmother of Sakshi teaches her to greet her elders. She is learning good _____ from her grandmother.

Q. 4

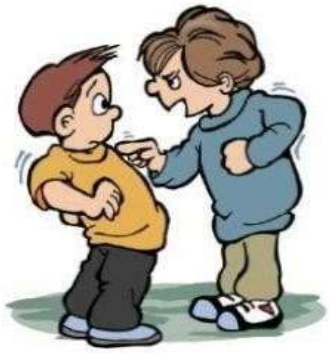

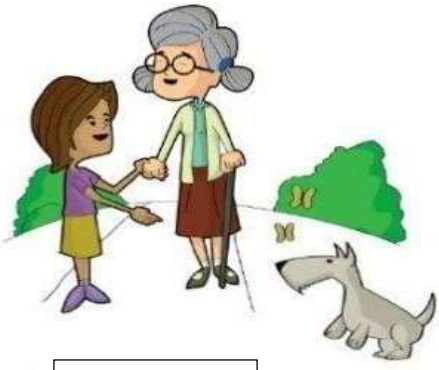

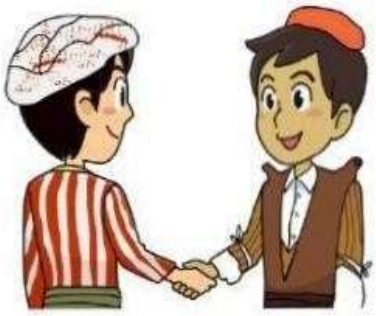

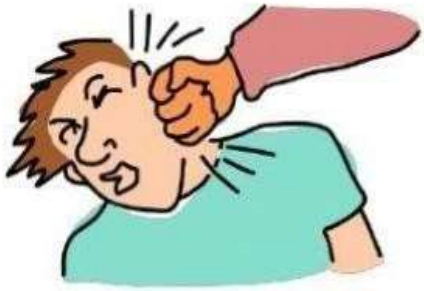

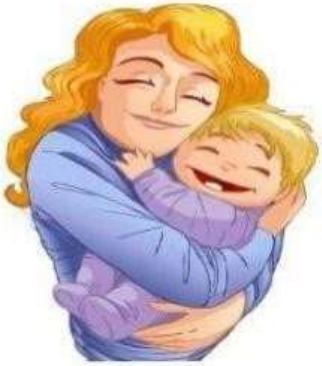

a. Identify the following as Good touch or Bad touch.

b. List some ways to protect yourself from bad touch.

Art Holiday homework

Class - IV

1 -3D Craft NEST

page number 23

2 - Worli Art on Canvas Size A3

page number 35

COMPUTER SKILLS

CLASS -IV

HOLIDAY HOMEWORK

Do the worksheet.

Home Data Inventory

- Create a list of 5 digital items at home and where their data is stored
  For example:-
  - TV → Internal storage
  - Phone → Cloud & memory card
  - Fridge (if smart) → Internal chip
- Do it on A4 Size sheet. Show your creativity.

Discovering memory types

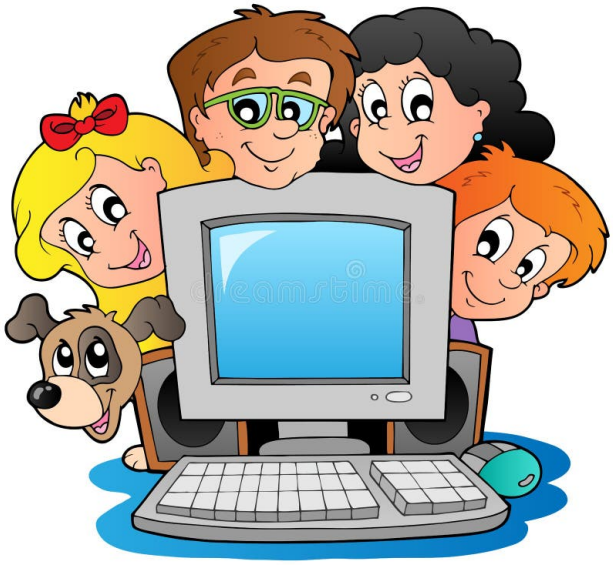

- Make a beautiful chart on types of memories.
- Use A3 size sheet for the same.

WORKSHEET-1

COMPUTER SKILLS

CLASS – IV

NAME - _____SEC -_____DATE - _____

Q1. Identify the following storage devices and write their names.

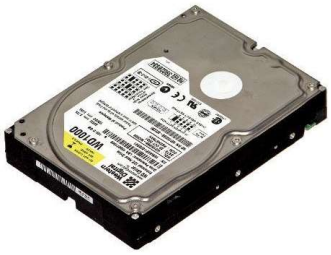	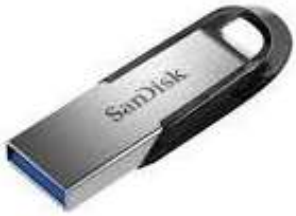
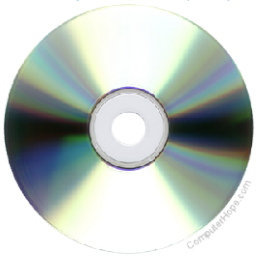	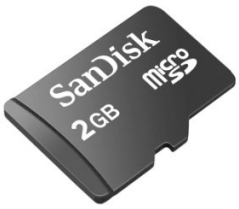
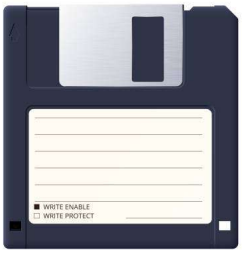	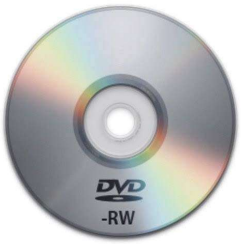

Q2.Learn the following table of unit of memory.

Units	Description
1 Byte	8 bits
1 Kilobyte (KB)	1024 Bytes
1 Megabyte (MB)	1024 KB
1 Gigabyte (GB)	1024 MB
1 Terabyte (TB)	1024 GB

Q3.Write the full forms of the following.

1. ROM -_____

2. RAM - _____

3. CD-R - _____

4. CD-RW - _____

5. DVD - _____

6. USB - _____